IB Music

Theory – Semitones and Whole Tones

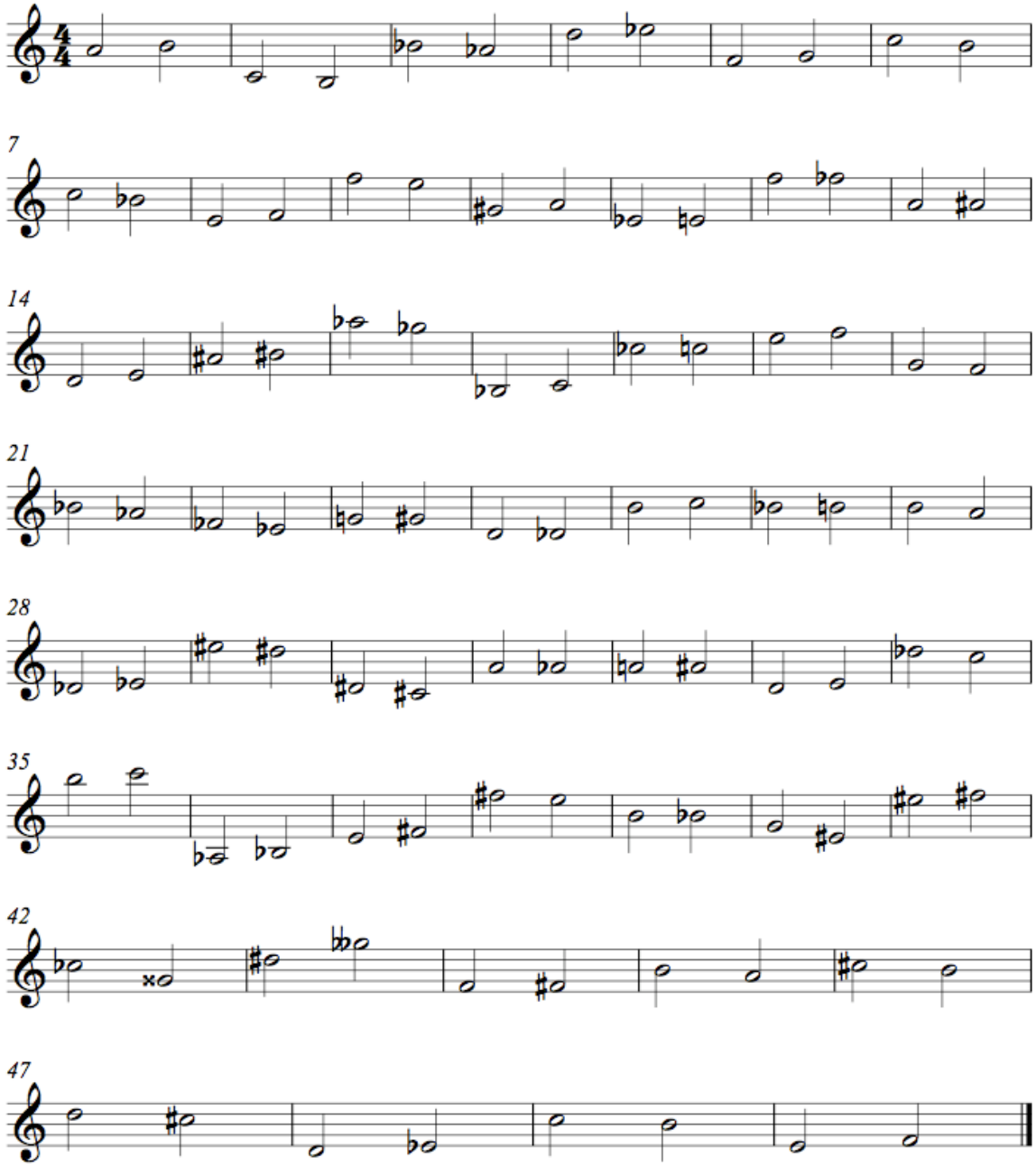

By writing "S" or "W" below each measure, identify each of the following intervals as either a semitone (half-step) or whole tone (whole step.)